Bruchdenken

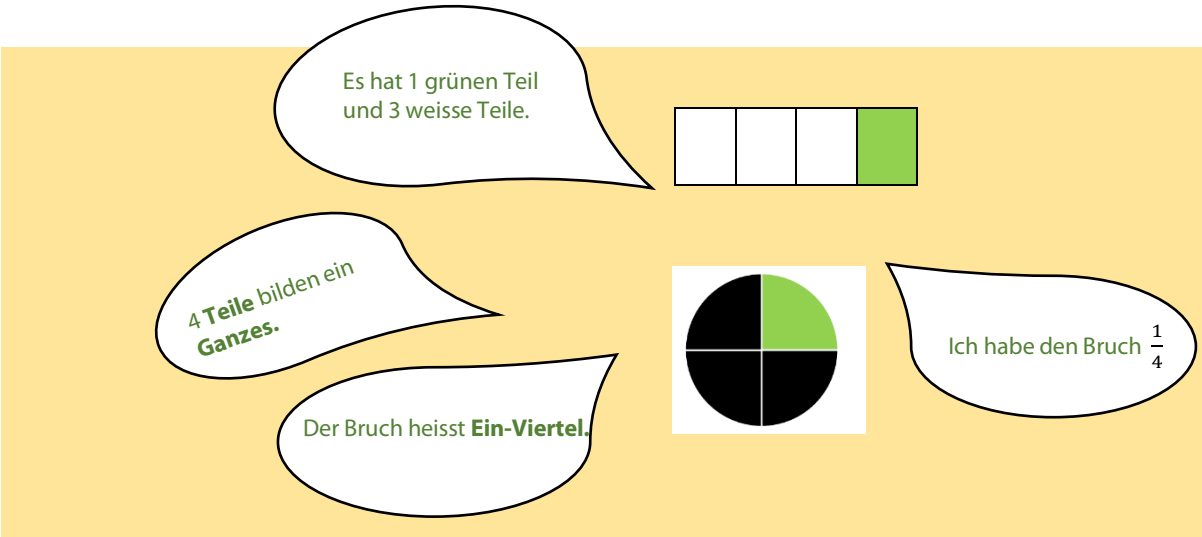

1 **Verbinde.**

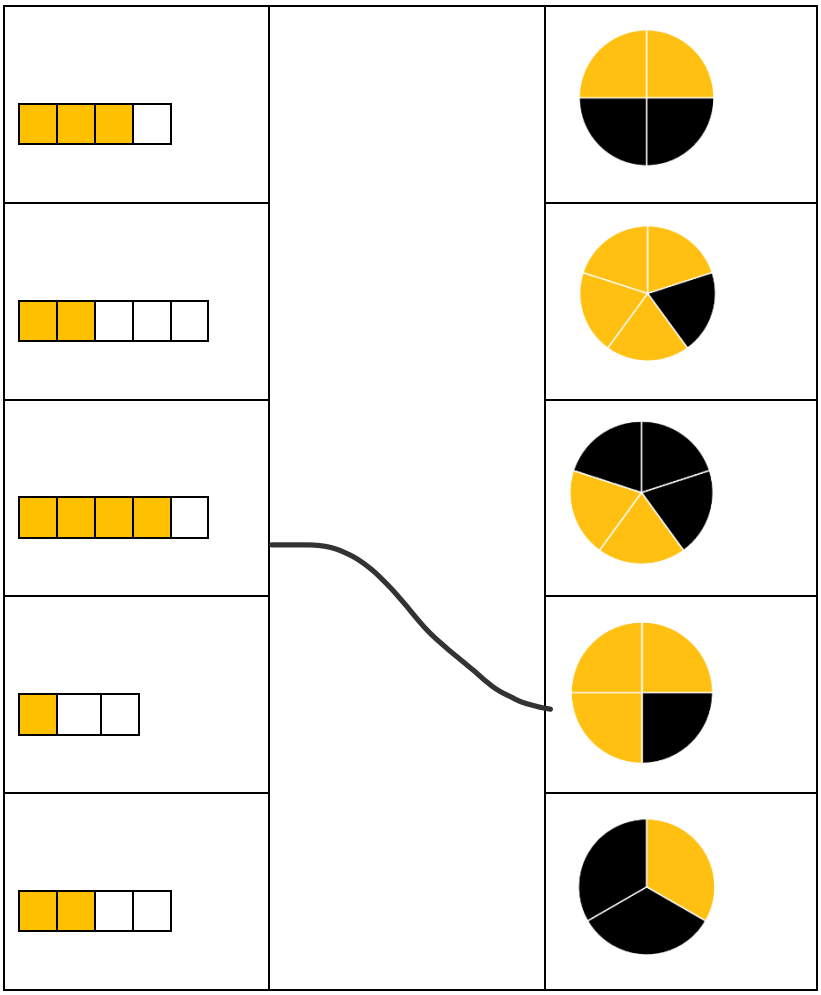

Bruchdenken

2 **Verbinde.**

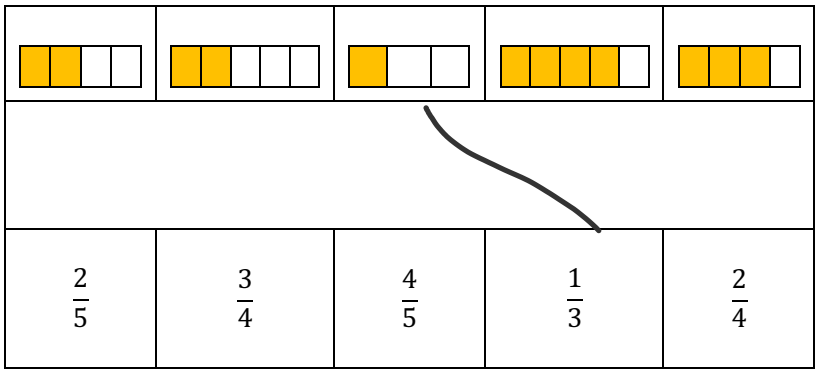

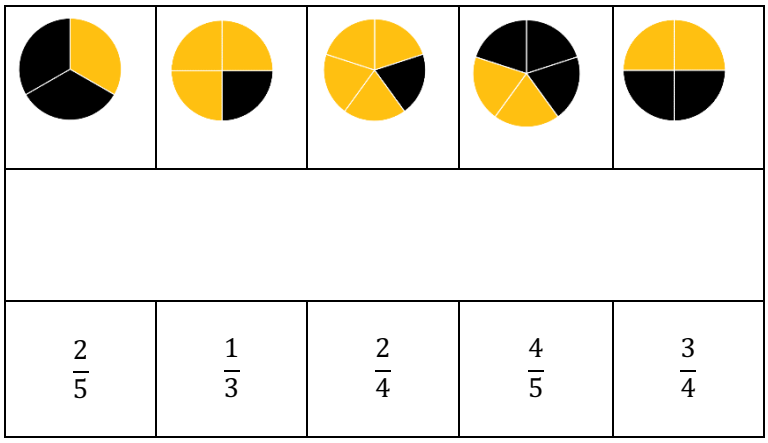

3 **Male aus.**

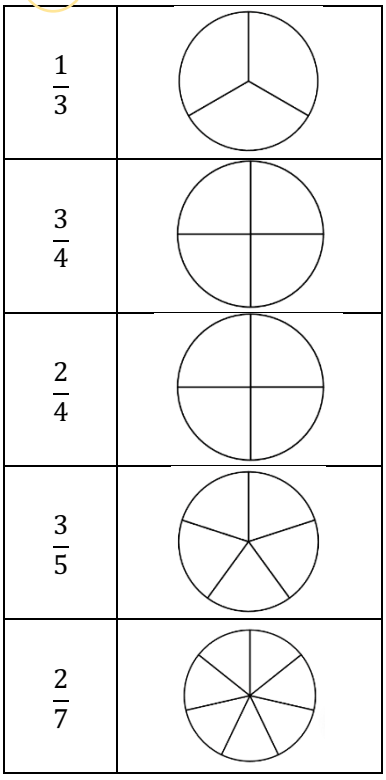

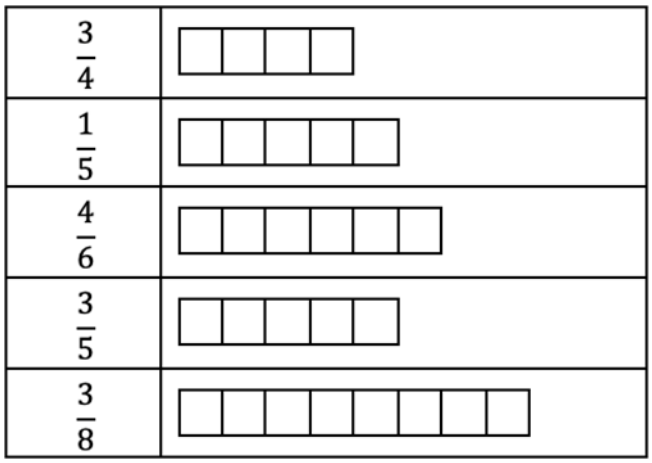

Bruchdenken

4 **Schreibe den Bruch.**

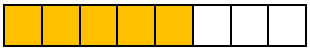	
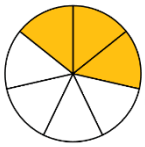	
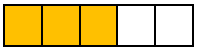	
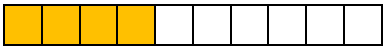	
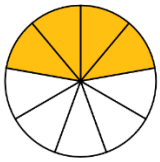	
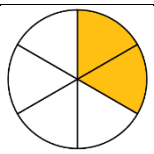	

Bruchdenken

5 **Male selbst Teile aus. Schreibe den Bruch.**

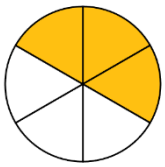	$\frac{3}{6}$	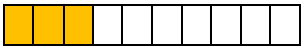	$\frac{3}{10}$